Name: _____

Find the Area of Each Rectangle (A)

Directions: Find the area of each of the following rectangles.

Each 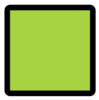 equals 1 square unit.

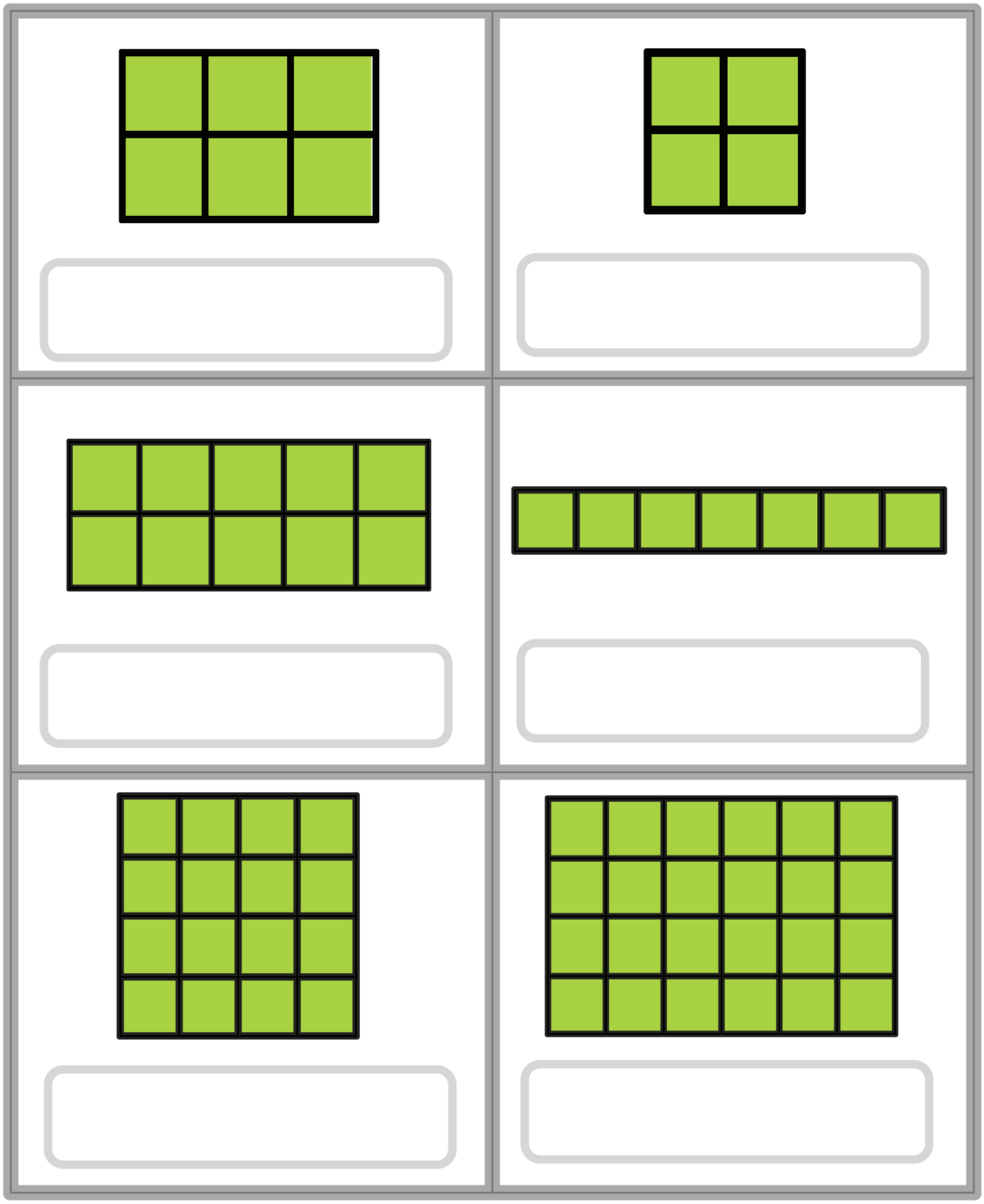

Mashup Math LLC | All Rights Reserved | Get More K-12 Math Worksheets at www.mashupmath.com

ANSWER KEY

Each 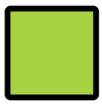 equals 1 square unit.

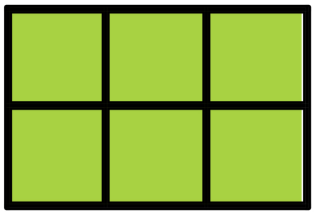

6 square units

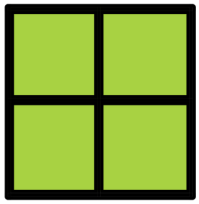

4 square units

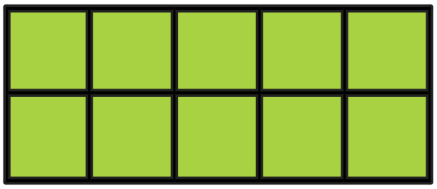

10 square units

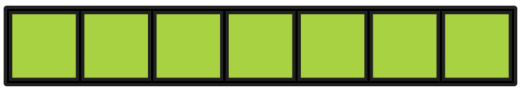

7 square units

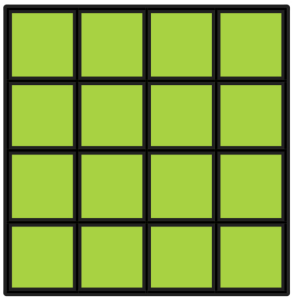

16 square units

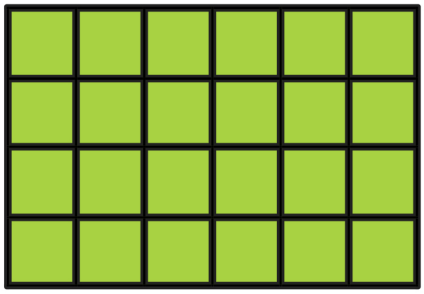

24 square units

Mashup Math LLC | All Rights Reserved | Get More K-12 Math Worksheets at www.mashupmath.com