Name: _____

Drawing Rectangles of Different Areas (A)

Directions: Use the grids below to draw a rectangle with the given area. Note that there can be several different ways to draw each rectangle! **The first example has already been completed for you.**

Area of 4 square units

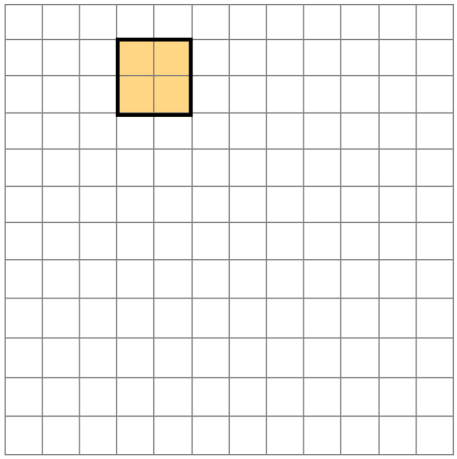

Area of 6 square units

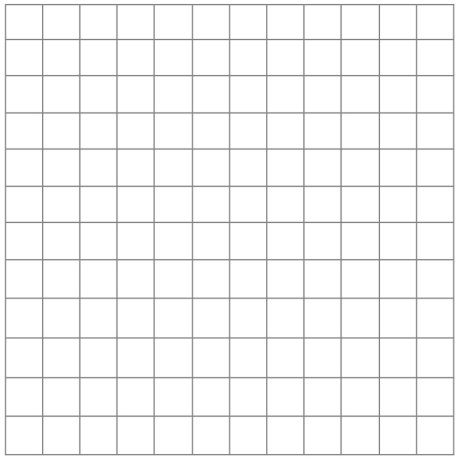

Area of 12 square units

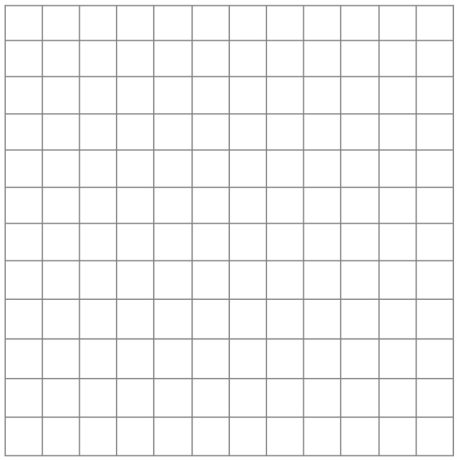

Area of 16 square units

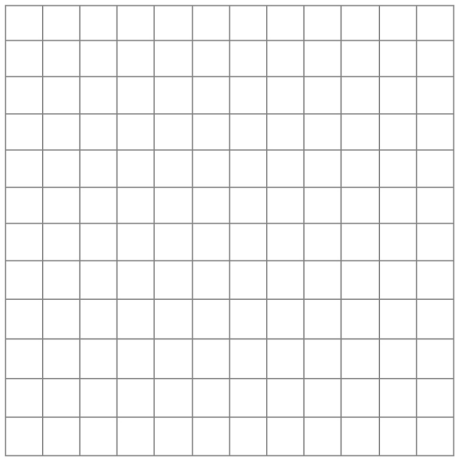

Mashup Math LLC | All Rights Reserved | Get More K-12 Math Worksheets at www.mashupmath.com